Count in halves

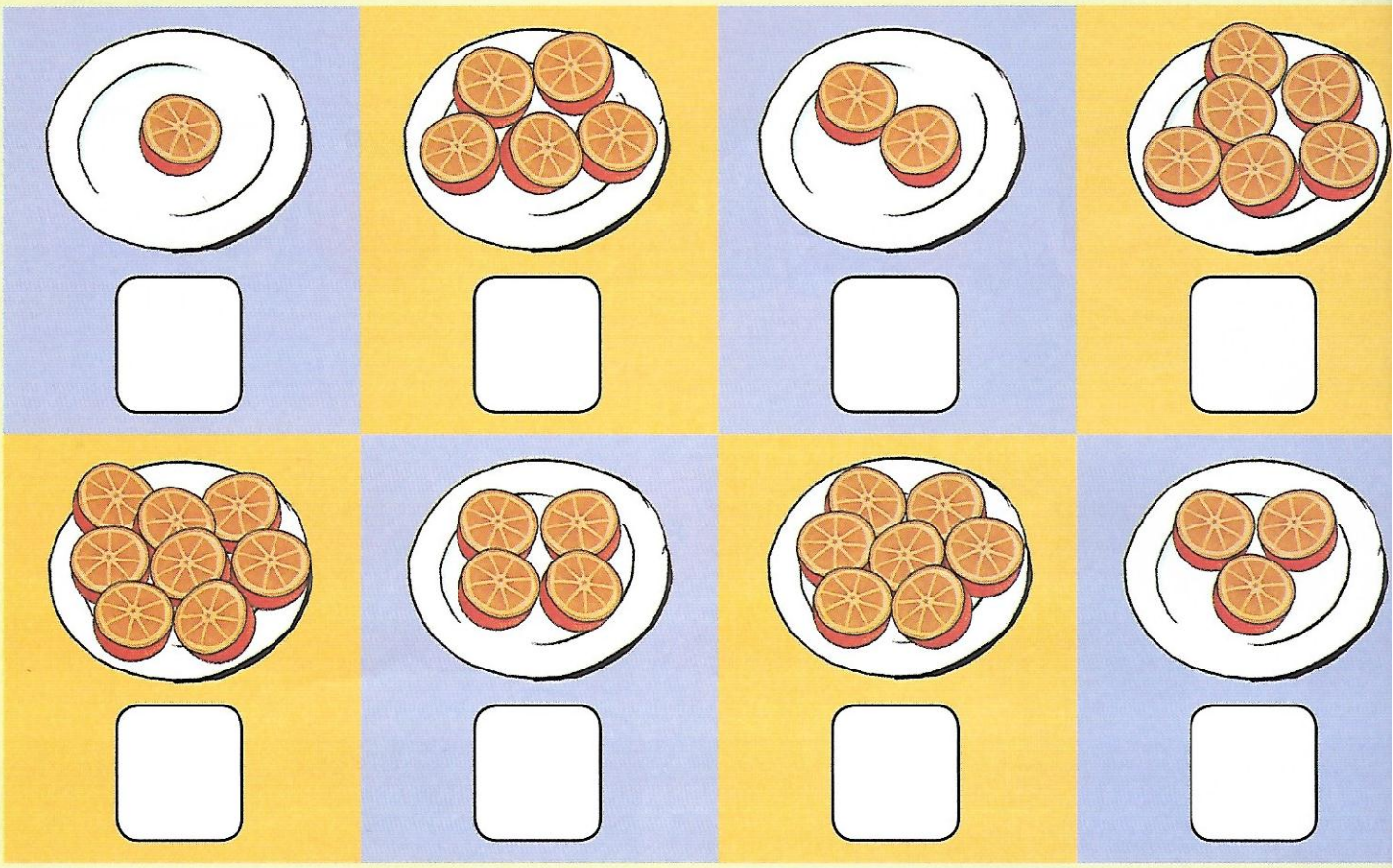

Smallest Bigges

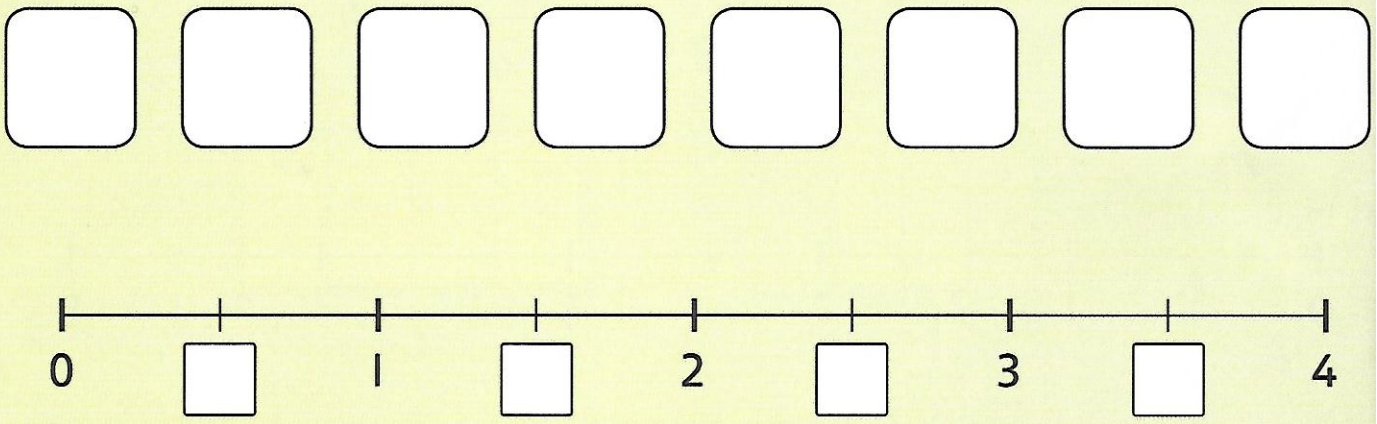

Write how many oranges there are in halves or whole numbers in each picture.
Write all your answers in order. Write the half numbers on the number line.

ACTION Use pretend oranges to help you.

THINK Continue counting in halves past four. How far can you get?