Count in halves and quarters

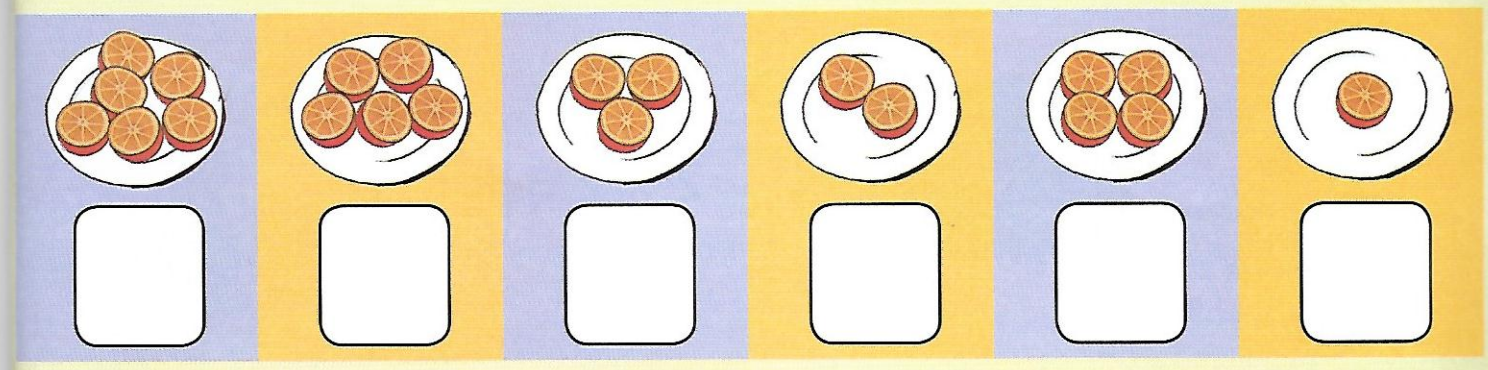

Smallest Biggest

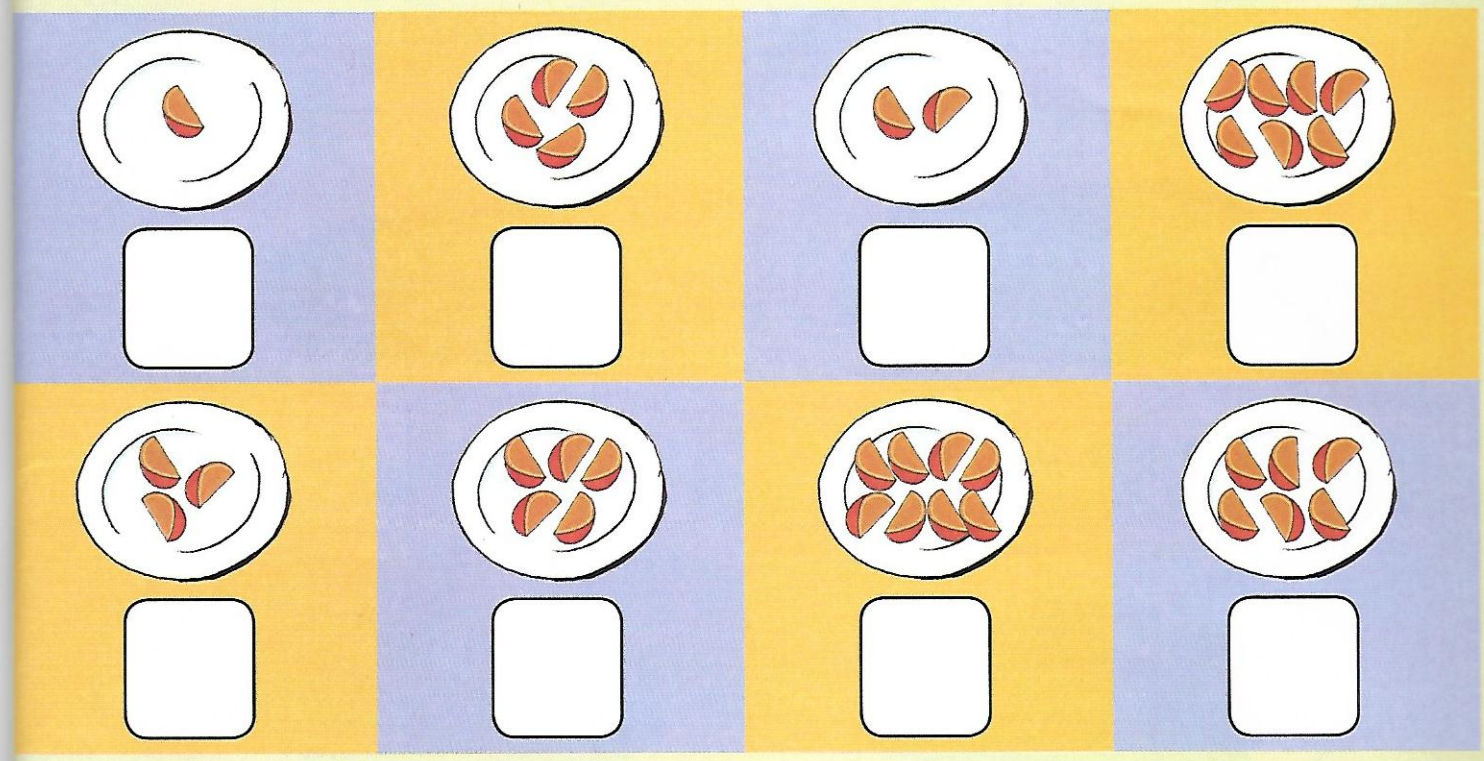

Smallest Biggest

Write how many oranges there are. Write the answers in order.

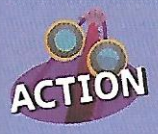

Use the fraction cards on Resource sheet 602 to help you.

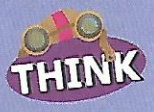

Continue counting in quarters past 2. How far can you get?